BHARTIYA SHIKSHA BOARD
Module Paper - Ist Term
MATHEMATICS - Class 1
Session 2025-26

Time: 1 Hour **Max Marks: 20**

Instructions:

- Read the questions carefully.
- 10 minutes extra time is allowed to read this question paper. During this time, students will read the question paper only and not write the answer.
- This Question paper contains **6** questions.
- Write all the answers in this question paper only.

Q1.

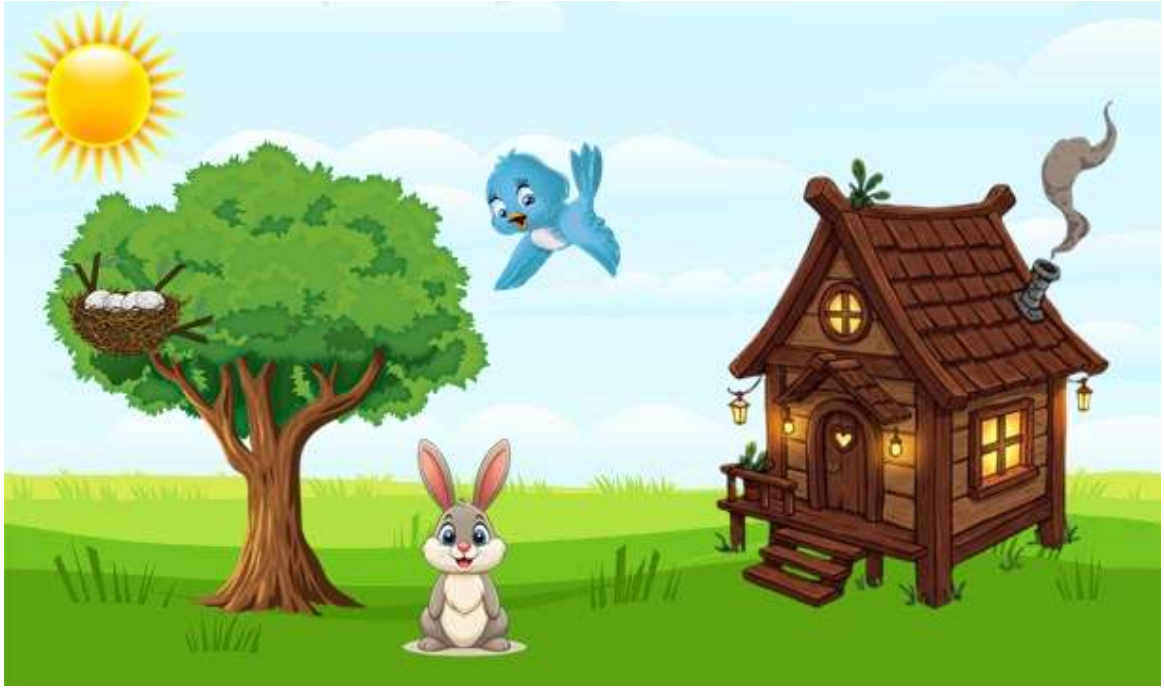

Look at the picture and encircle the correct: 1 x 4 = 4 Marks

(a) The sun is **above** / **under** the tree.

(b) The hut is **near** / **far** from tree.

(c) The nest is **under** / **on** the tree.

(d) The rabbit is **above** / **under** the tree.

Q2. Think and tick the correct option: 1 x 2 = 2 Marks

(a) When entering a temple, we place our shoes **inside** / **outside** the gate.

(b) We clean our room and put garbage **inside** / **outside** the dustbin.

Q3. Match the following objects with similar shapes: 1 x 4 = 4 Marks

A	B
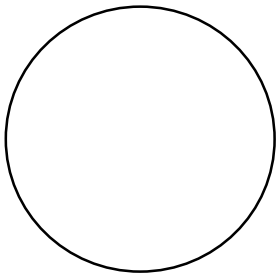	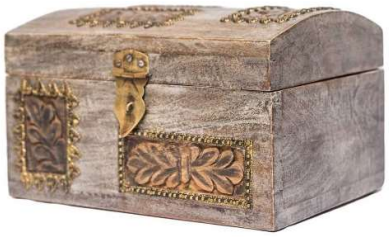
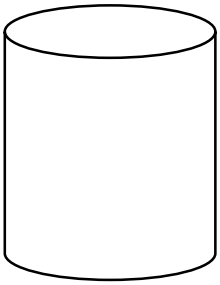	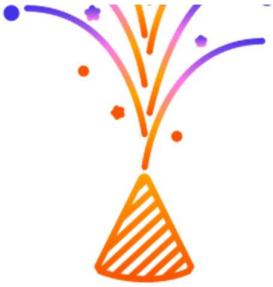
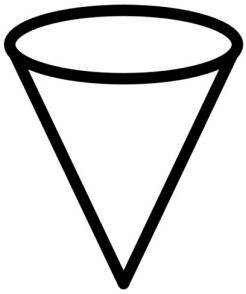	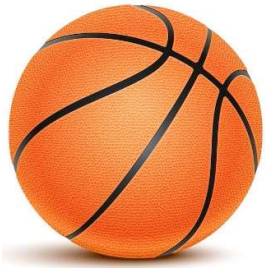
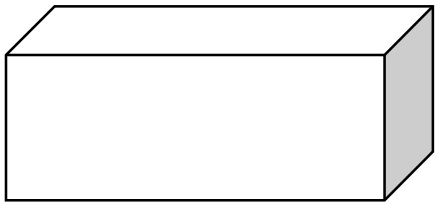	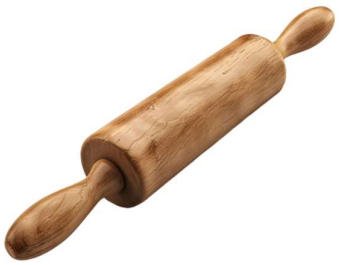

Q4.

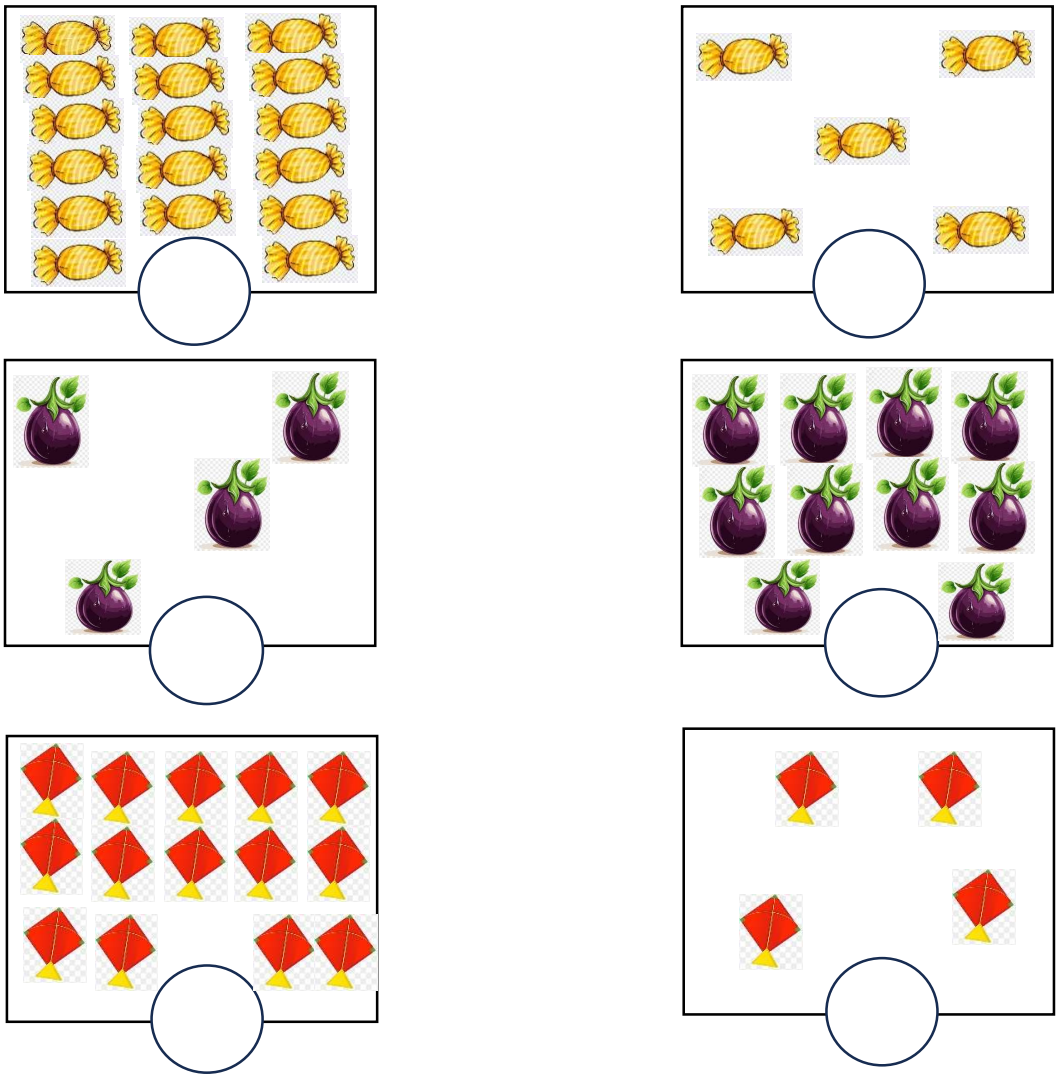

Identify more or less: 1 x 4 = 4 Marks

Colour the circle which is more in number

Q5.

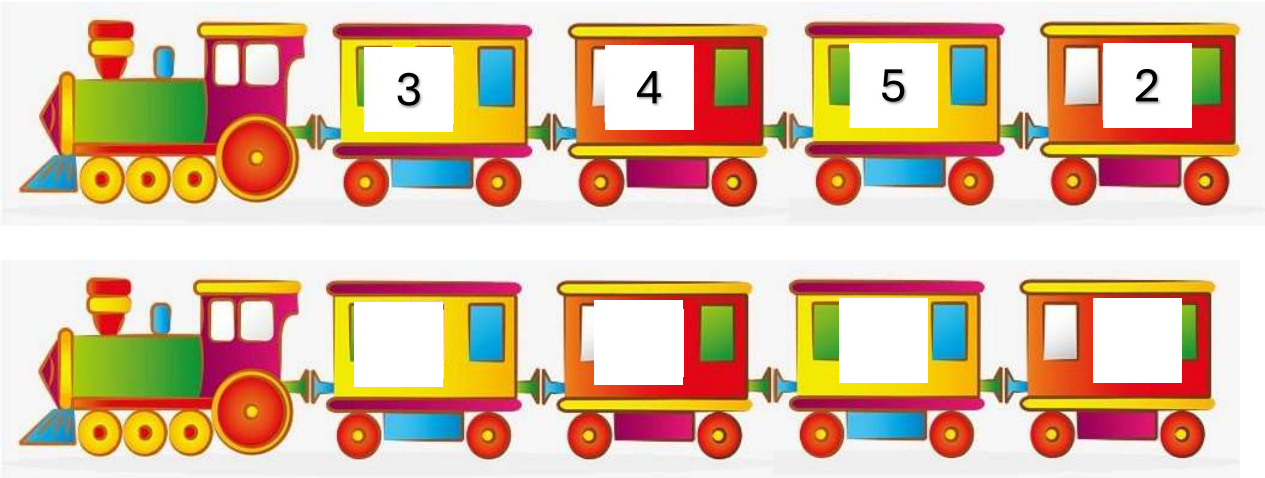

Rearrange the train coaches: 1 x 2 = 2 Marks

Q6. Look at the groups given below and answer the following: 1X4 = 4 Marks

OBJECTS	GROUP A	GROUP B	GROUP C
PENCILS	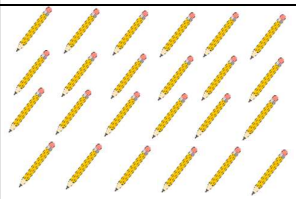	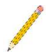	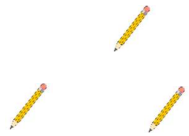
BALLS	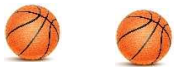	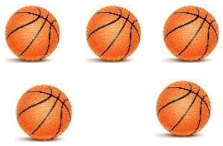	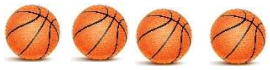
TOFFEES	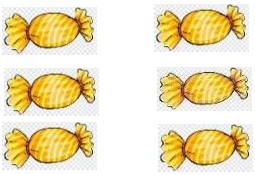	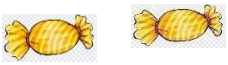	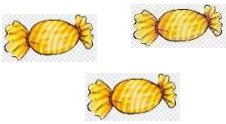
BOTTLES	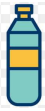	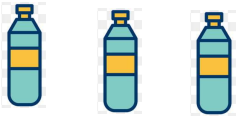	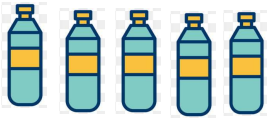

Attempt only 4 questions from the following:

(i) Which group has maximum number of pencils?

Ans. _____

(ii) Which groups have equal number of objects?

Ans. _____

(iii) Which group has less number of water bottles?

Ans. _____

(iv) Which group has 12 balls?

Ans. _____

(v) Which group has only 3 toffees?

Ans. _____